100 More, 100 Less

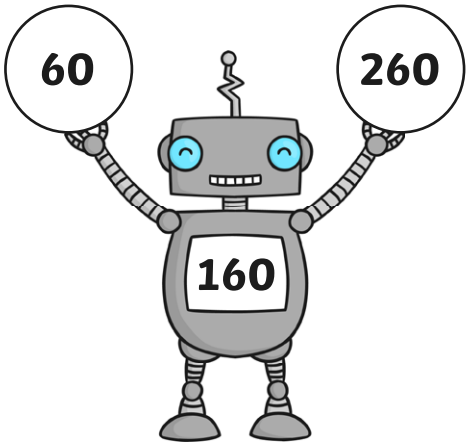

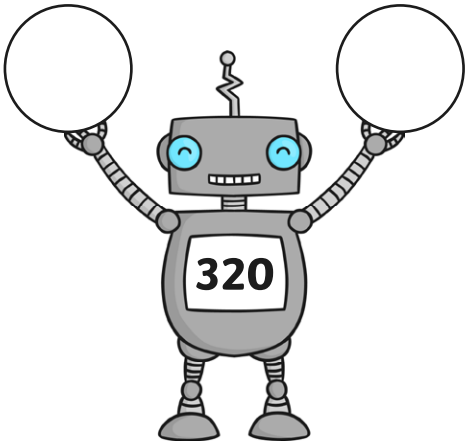

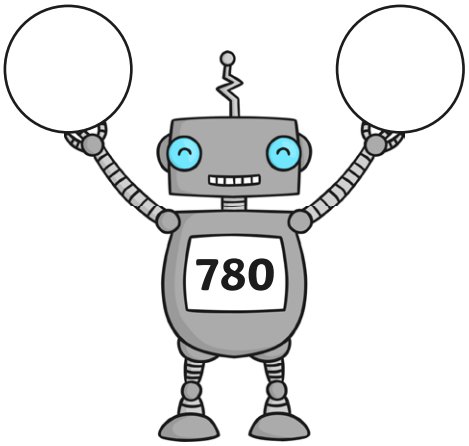

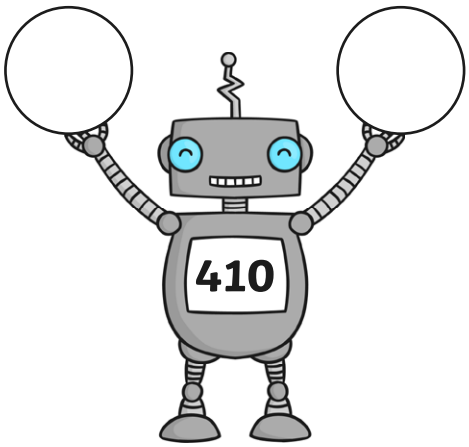

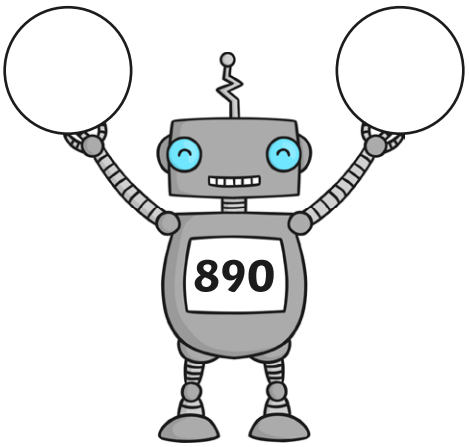

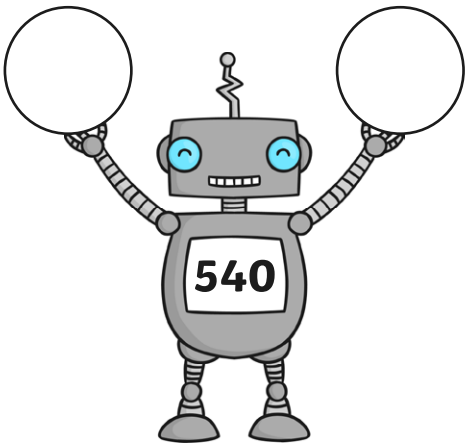

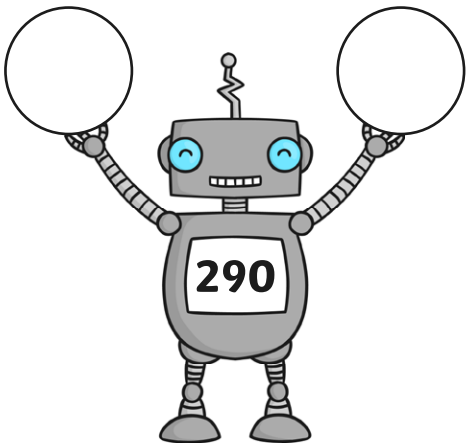

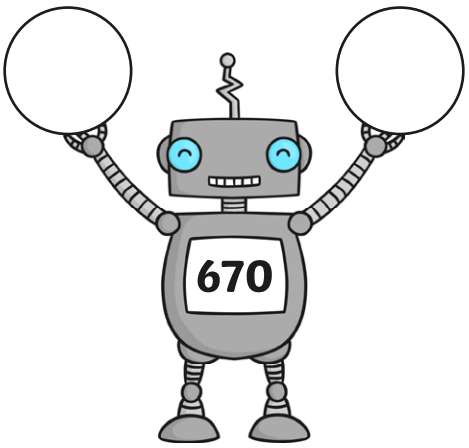

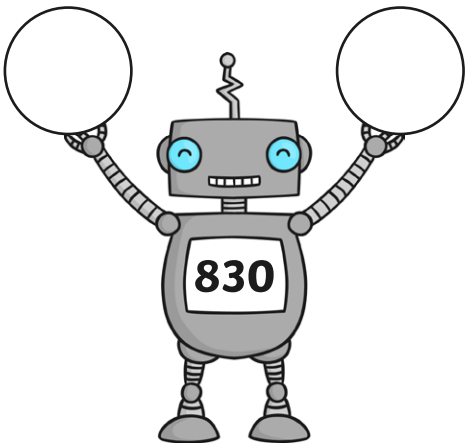

Can you find 100 more than and 100 less than the number in the robot's tummy?

100 More, 100 Less

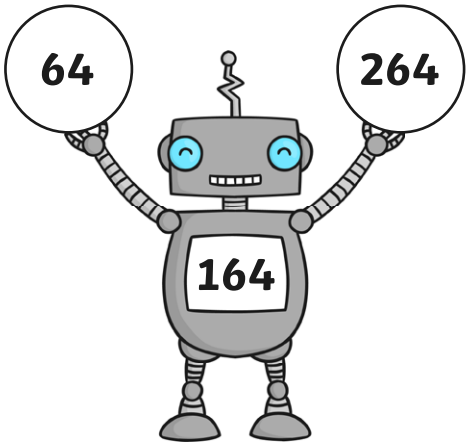

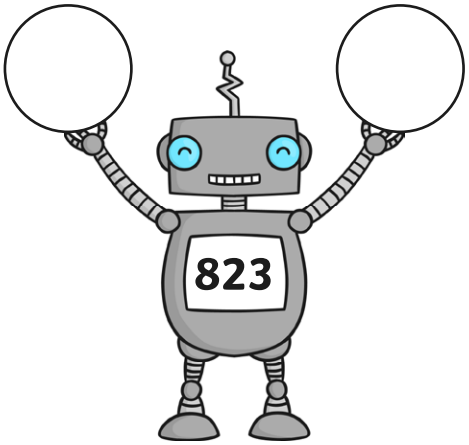

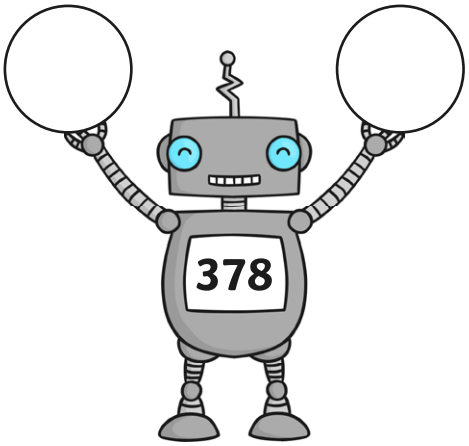

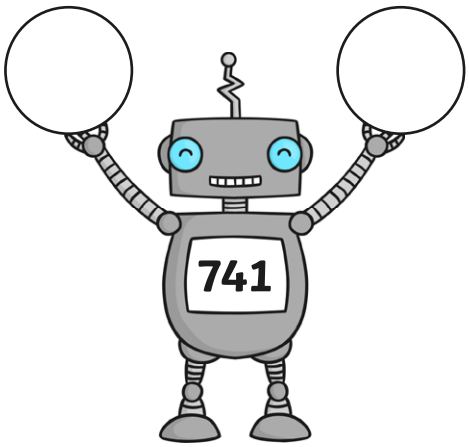

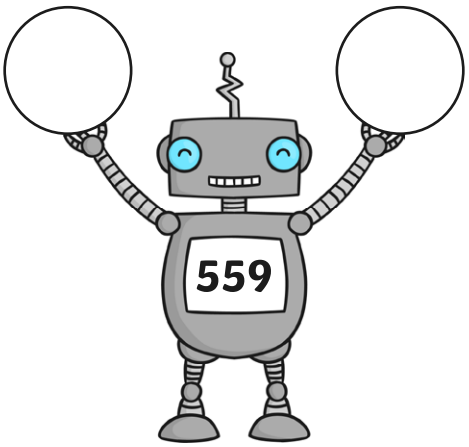

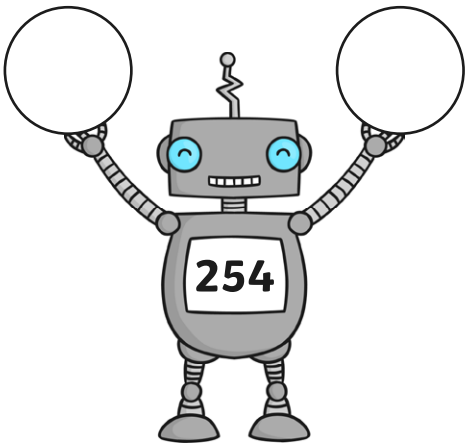

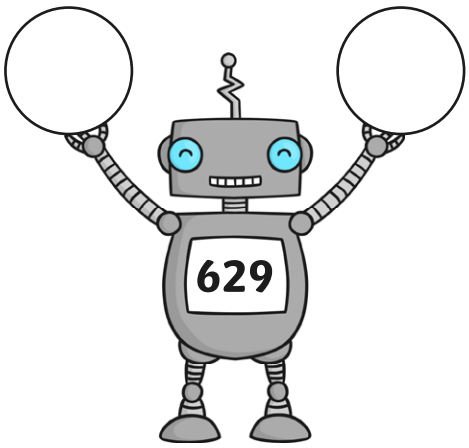

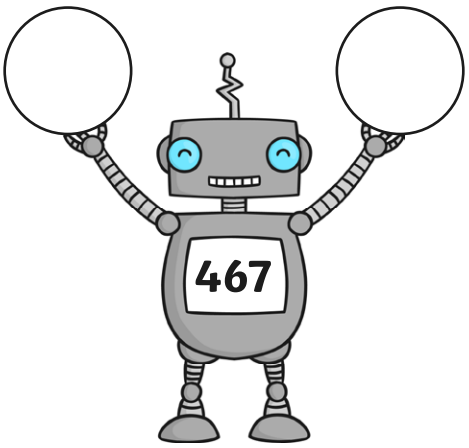

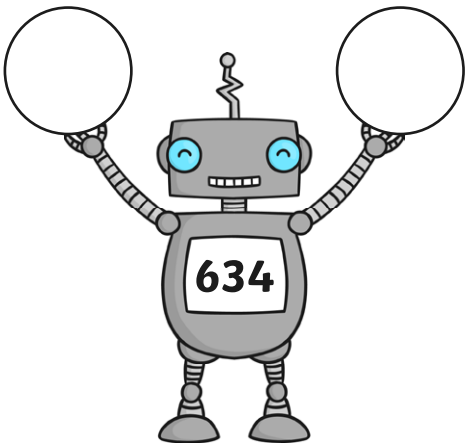

Can you find 100 more than and 100 less than the number in the robot's tummy?

100 More, 100 Less

1.

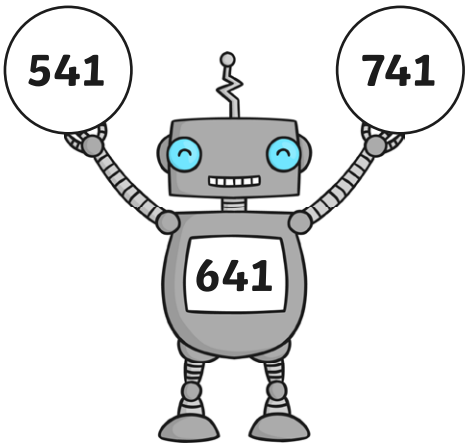

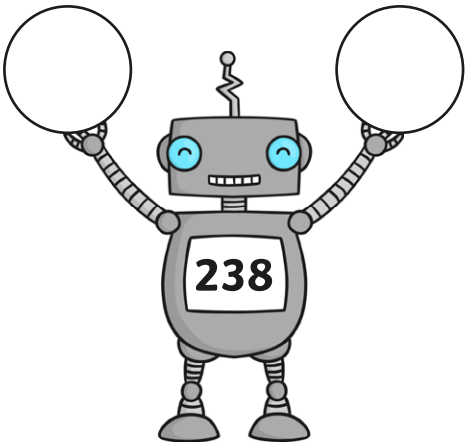

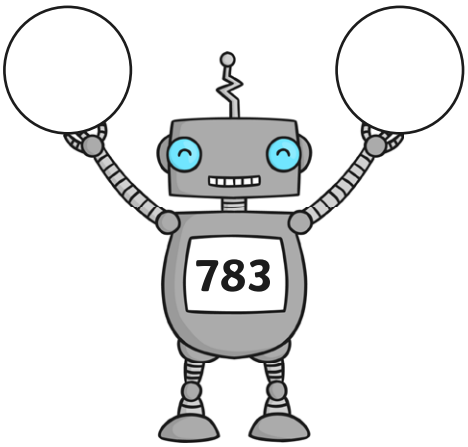

Can you find 100 more than and 100 less than the number in the robot's tummy?

2.

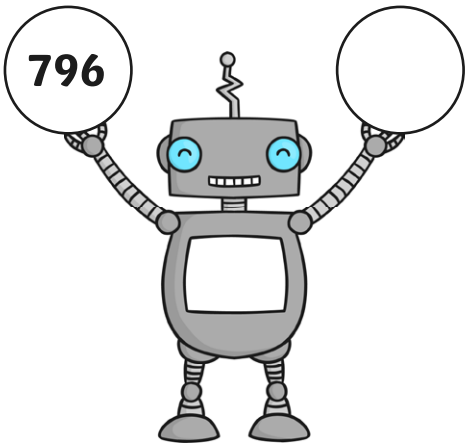

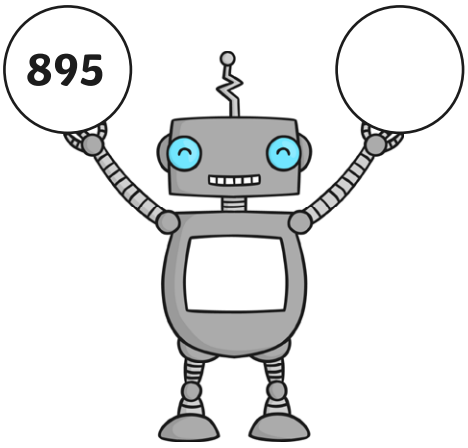

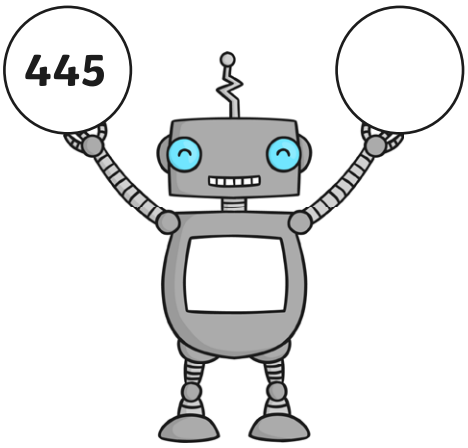

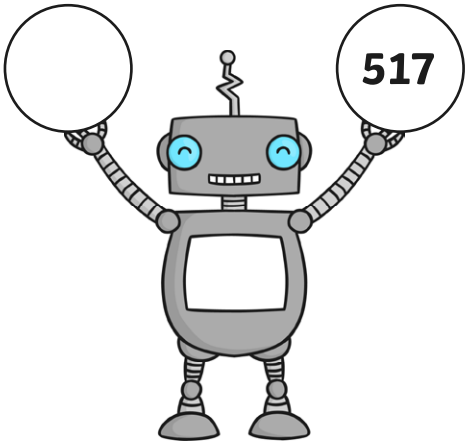

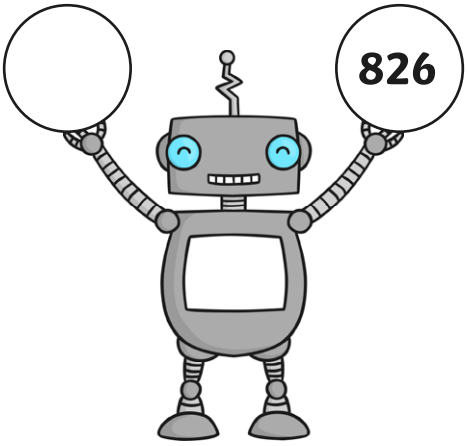

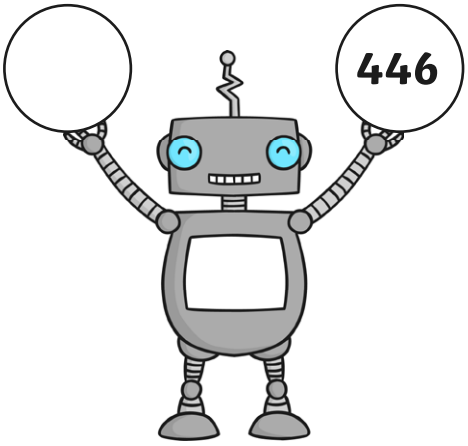

Can you find the missing numbers?