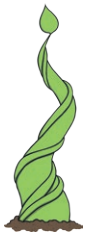

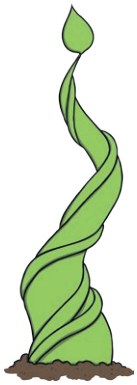

How many cubes tall is the beanstalk?

twinkl.com

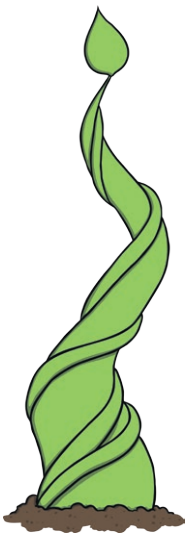

How many cubes tall is the beanstalk?

twinkl.com

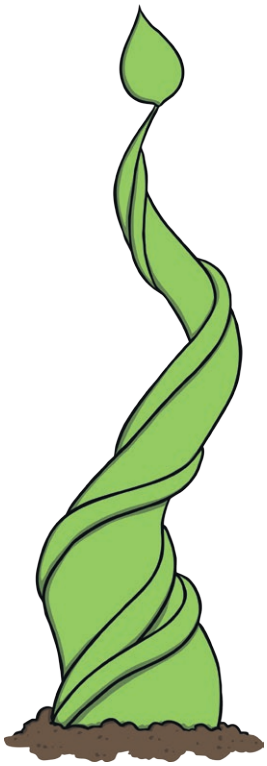

How many cubes tall is the beanstalk?

twinkl.com

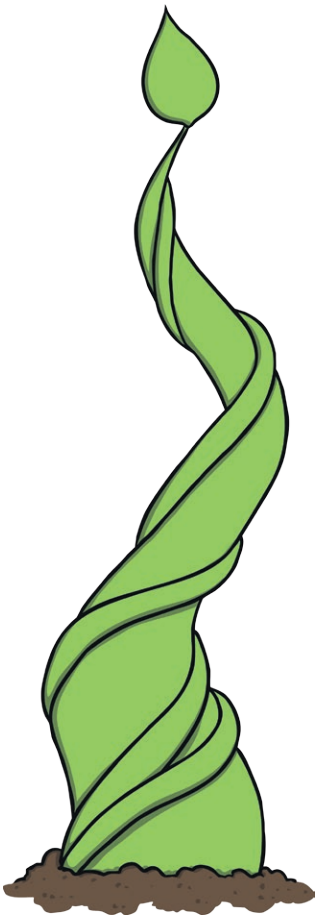

How many cubes tall is the beanstalk?

twinkl.com

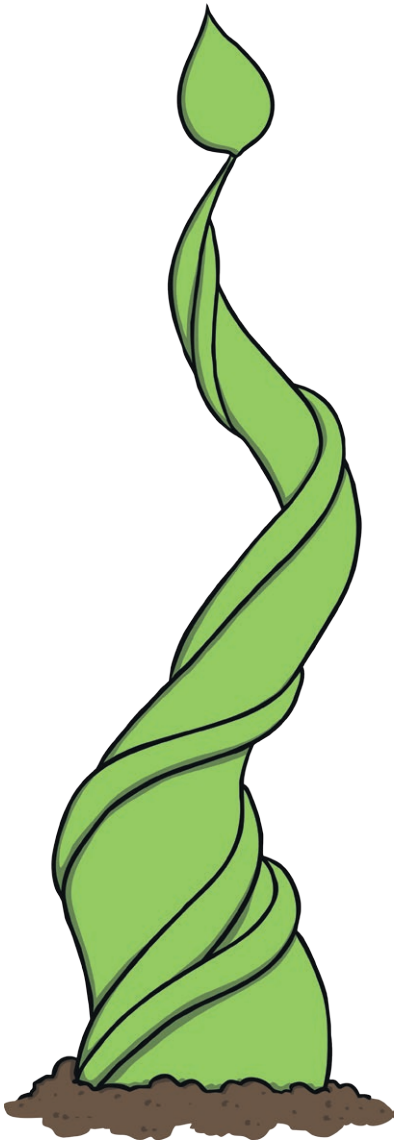

How many cubes tall is the beanstalk?

twinkl.com

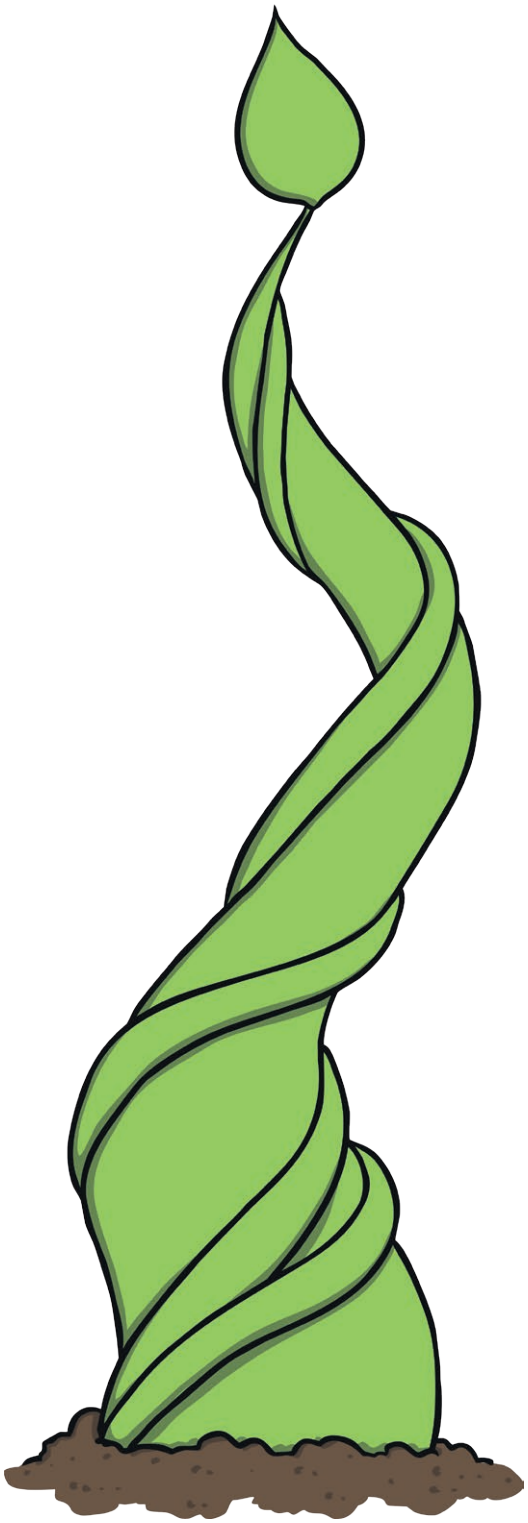

How many cubes tall is the beanstalk?

twinkl.com

How many cubes tall is the beanstalk?

twinkl.com